COUNTING COINS

Use the coins to pay for each item. Try to figure out two ways to come up with the same amount of money. Count the number of coins you used.

25¢ 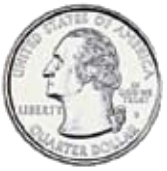
10¢ 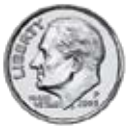
5¢ 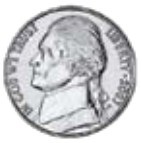
1¢ 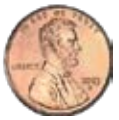

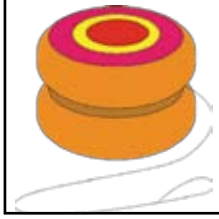 45¢					
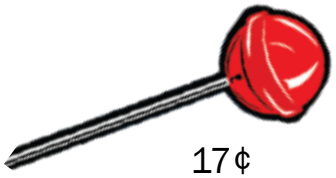 17¢					
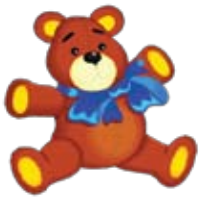 85¢					
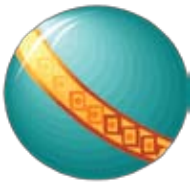 67¢					
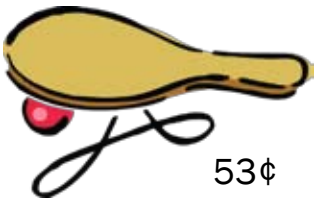 53¢					

Copyright © 2008, Family Time Charm

www.FAMILYTIMECHARM.com